Contents

LO: to represent numbers in a number line

Represent the following number on a 0 – 100 number line.

45

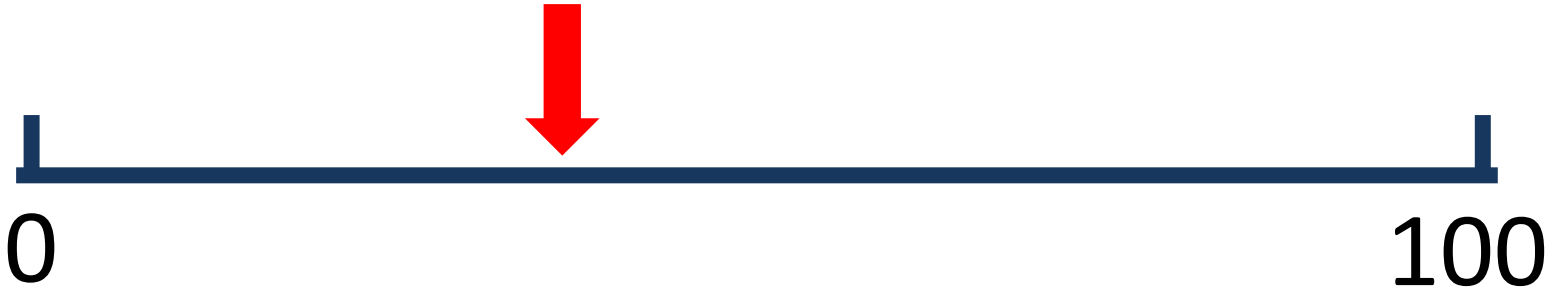

Click for answer

twinkl

Contents

68

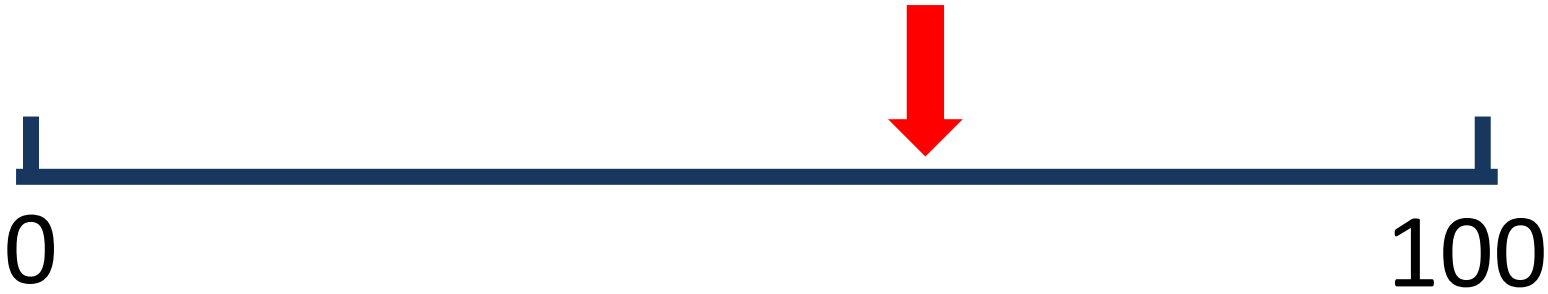

twinkl

Contents

12

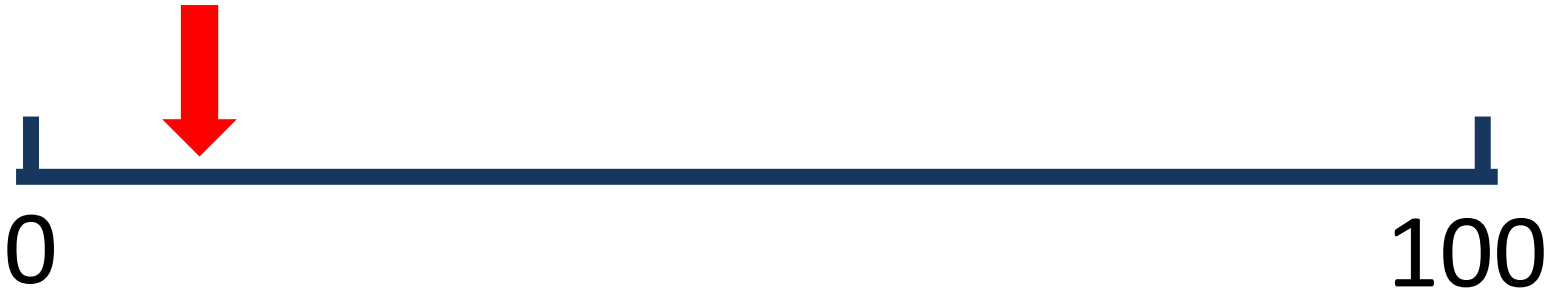

twinkl

Contents

34

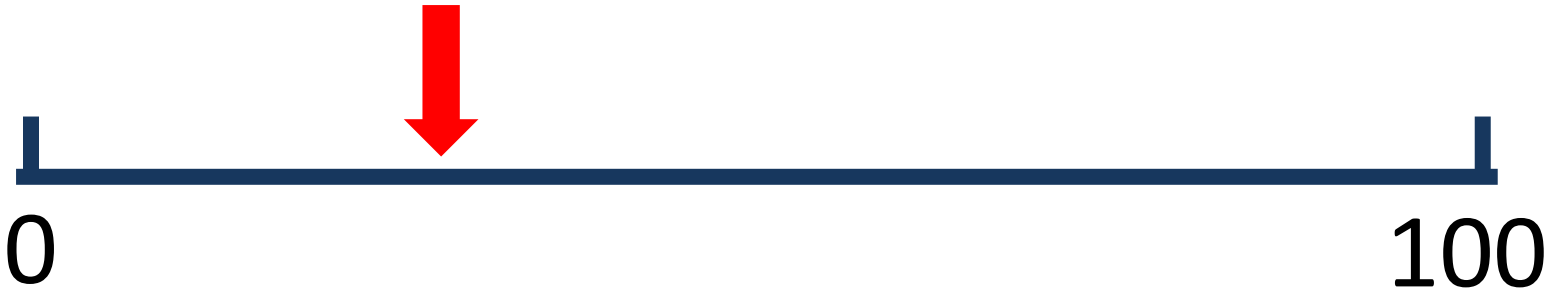

twinkl

Contents

90

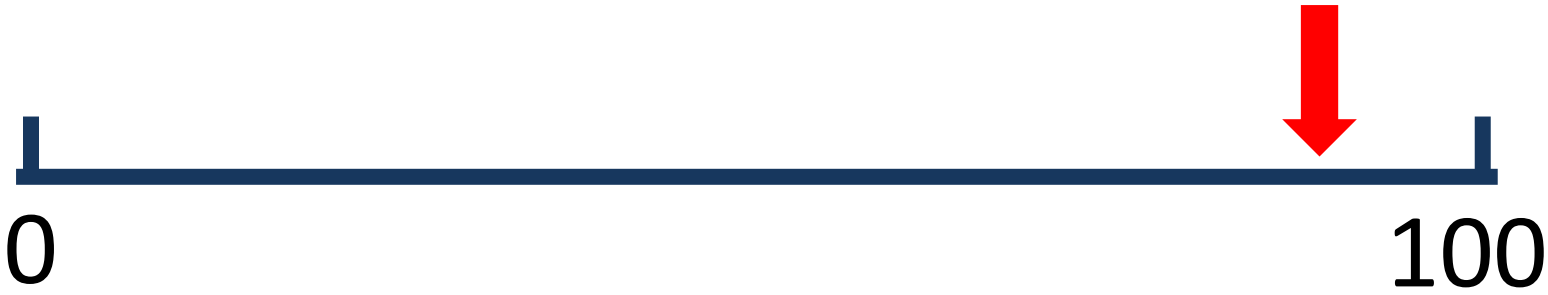

twinkl

Contents

50

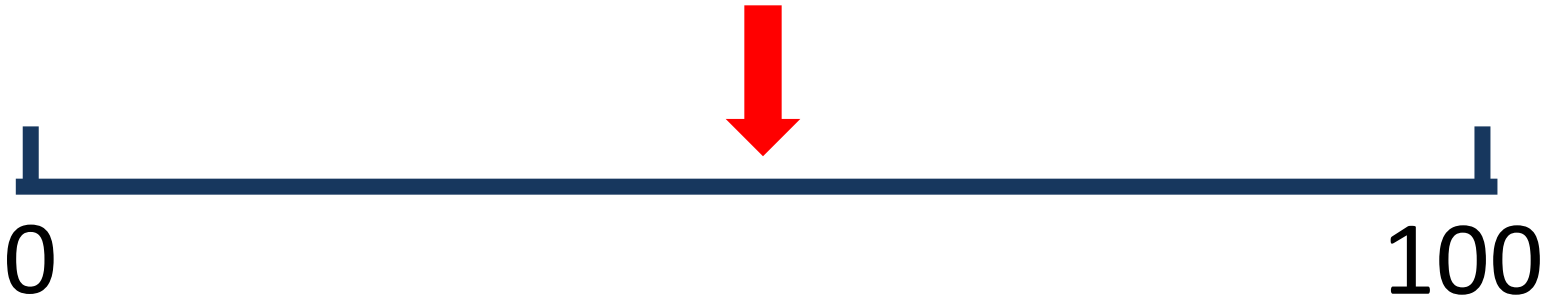

twinkl

Contents

25

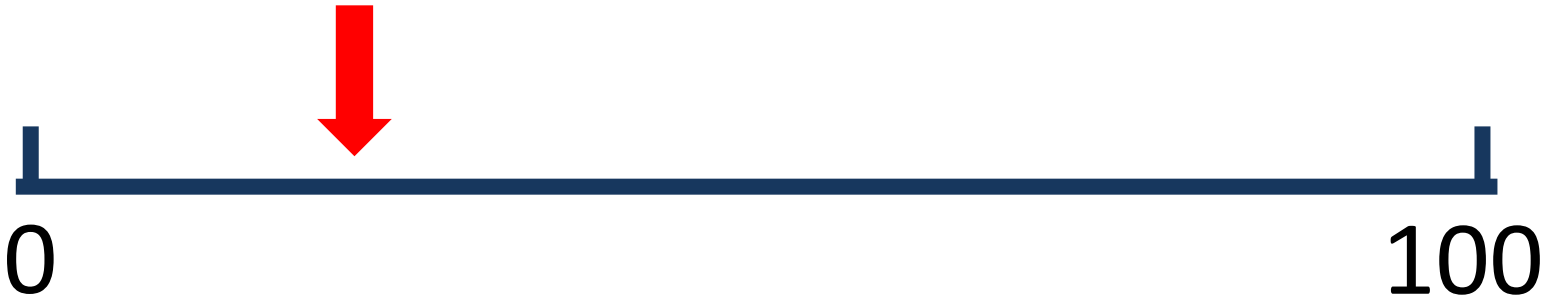

twinkl

Contents

80

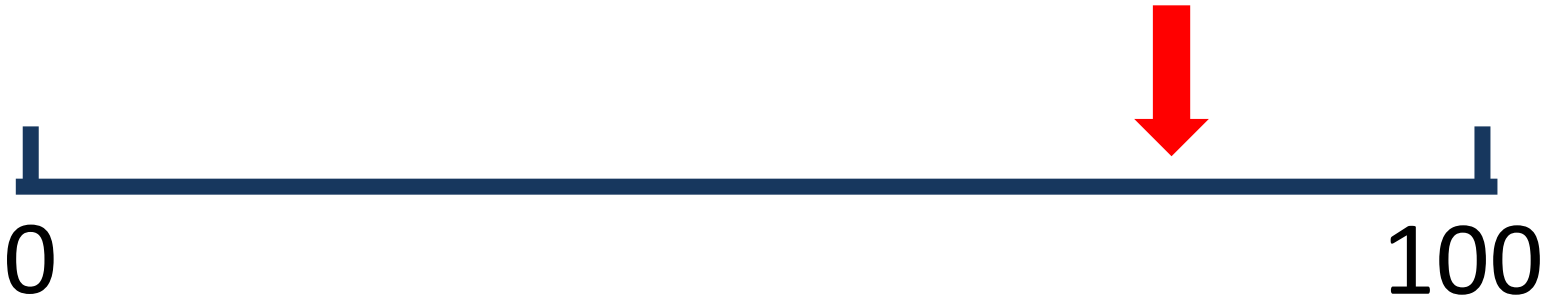

twinkl

Contents

40

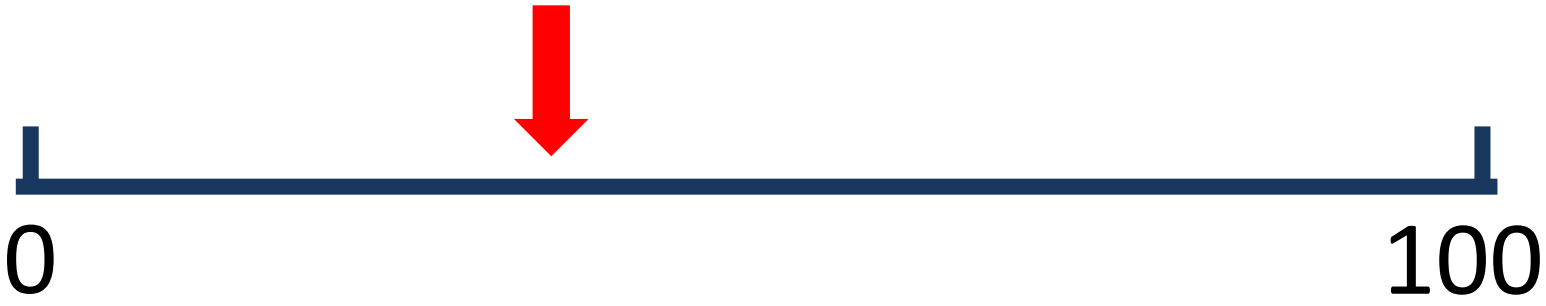

twinkl

Contents

10

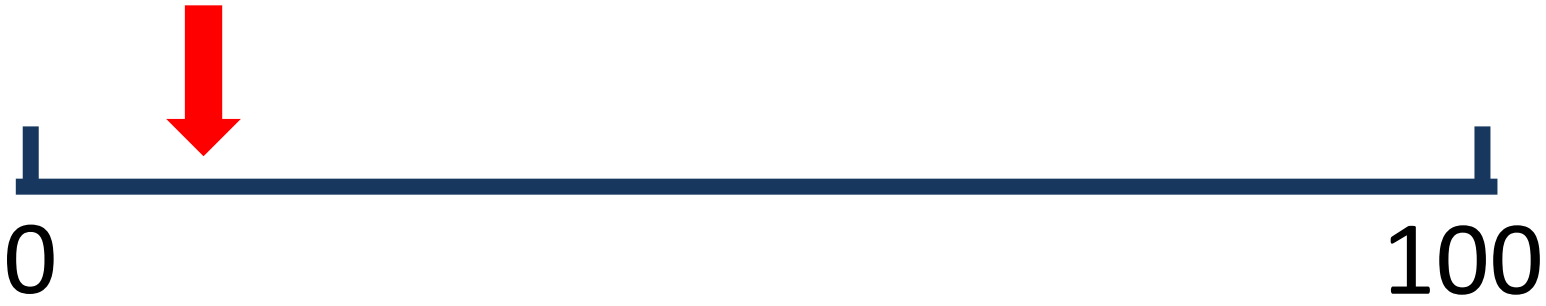

twinkl

Contents

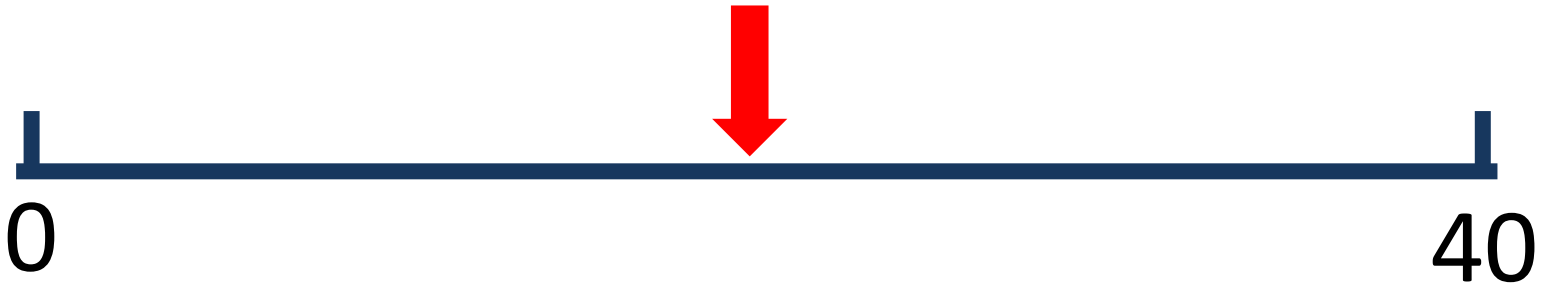

Represent the following number on a 0 – 40 number line.

20

Click for answer

twinkl

Contents

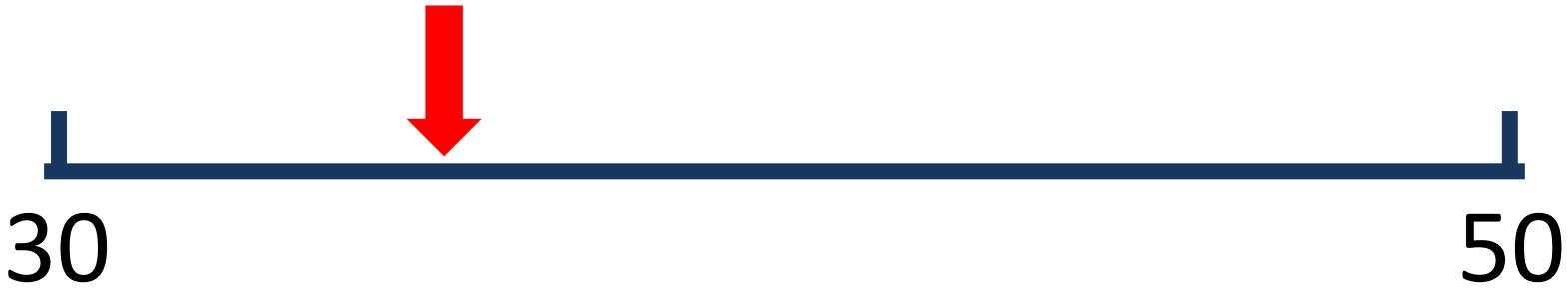

Represent the following number on a 30 – 50 number line.

35

twinkl

Contents

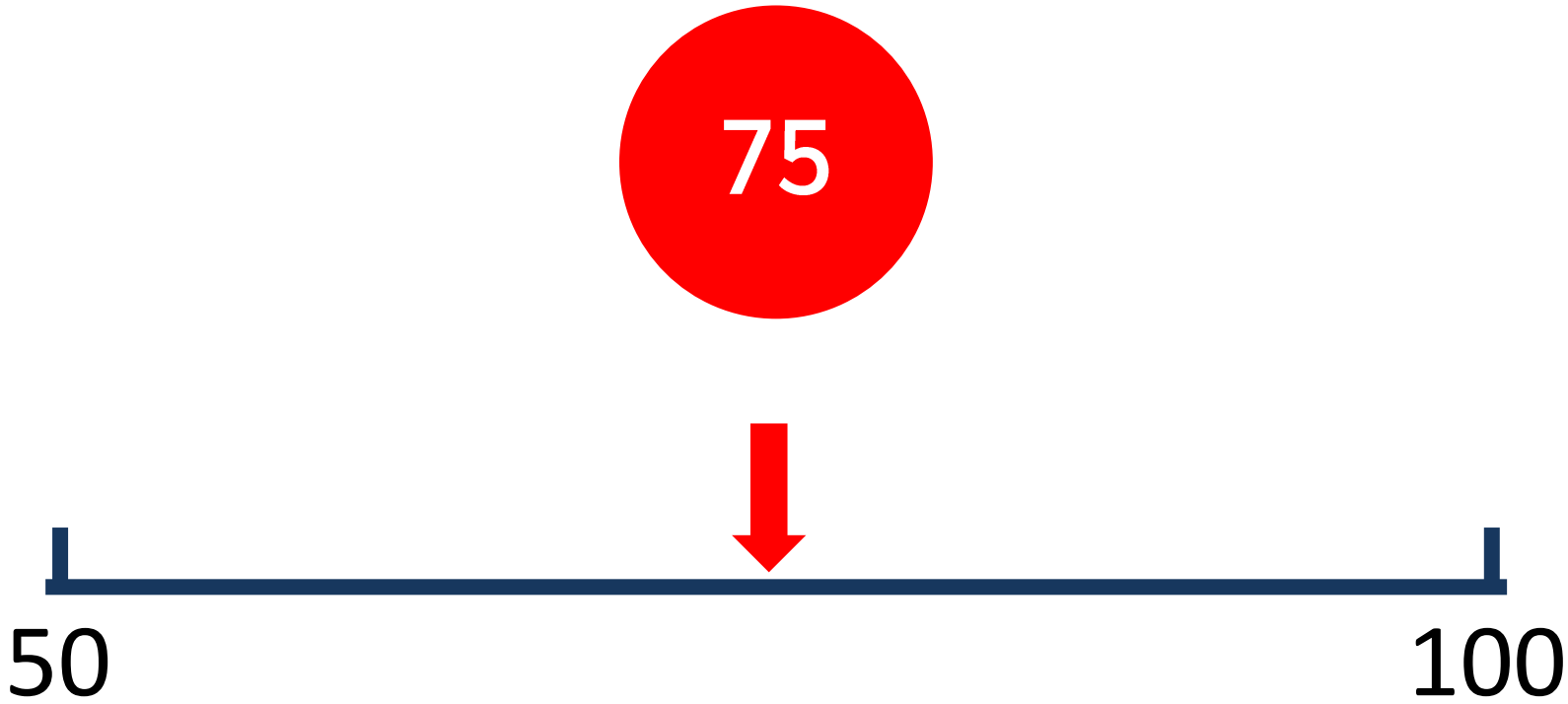

Represent the following number on a 50 – 100 number line.

twinkl

Contents

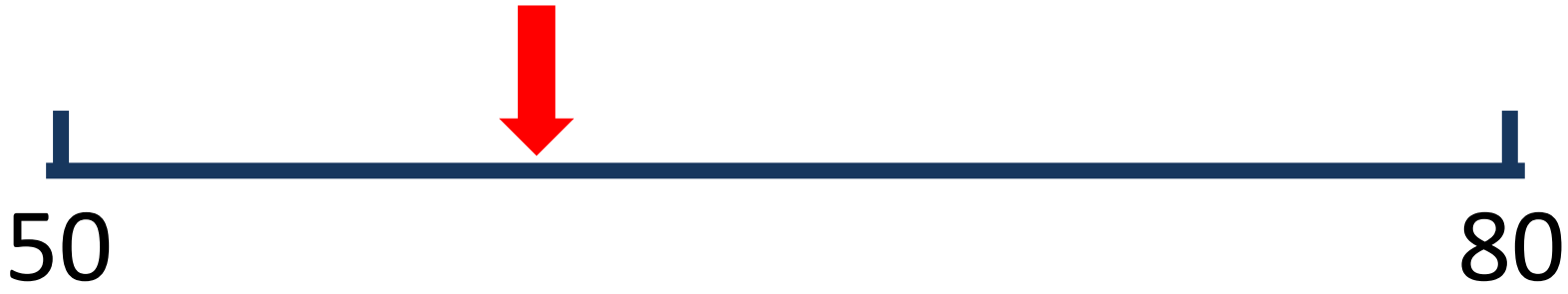

Represent the following number on a 50 – 80 number line.

60

twinkl

Contents

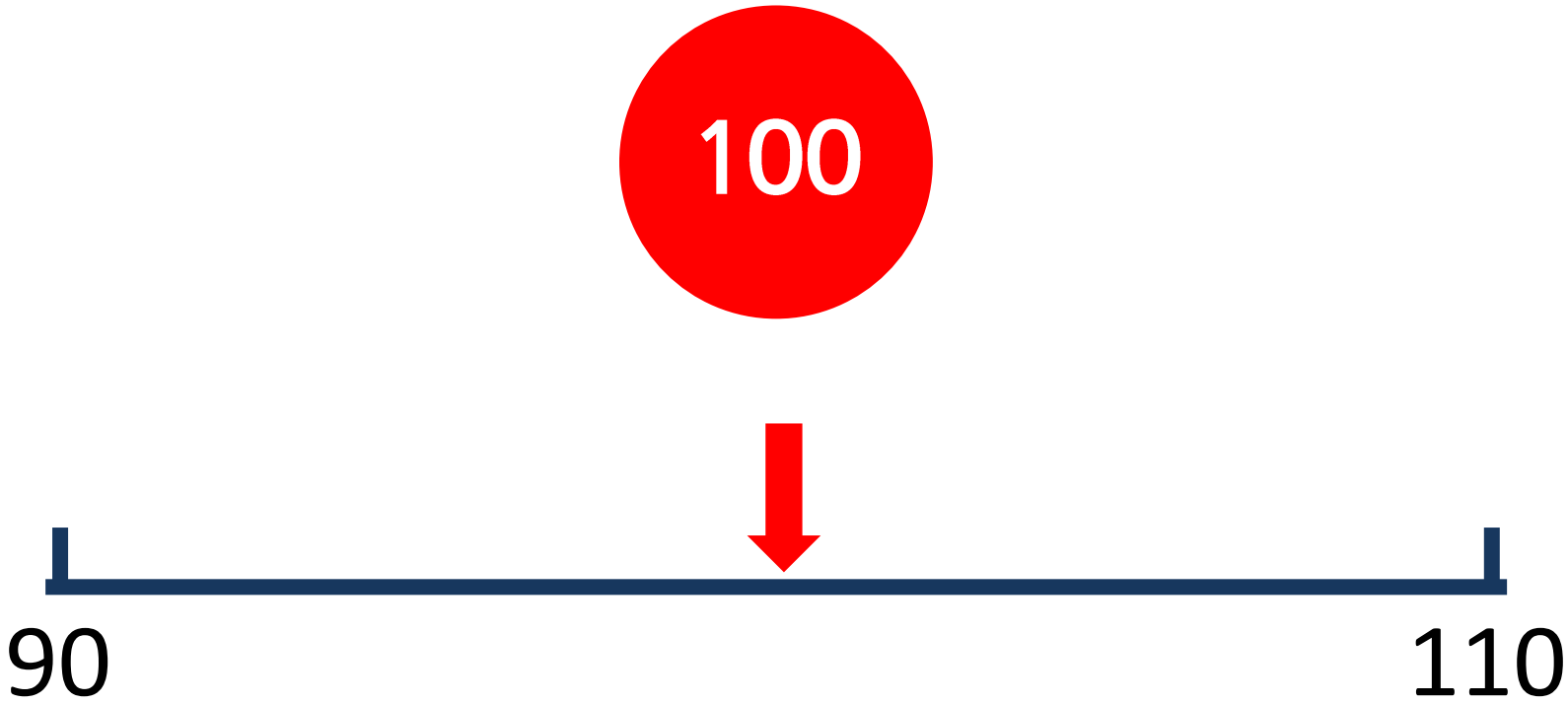

Represent the following number on a 90 – 110 number line.

twinkl

Contents

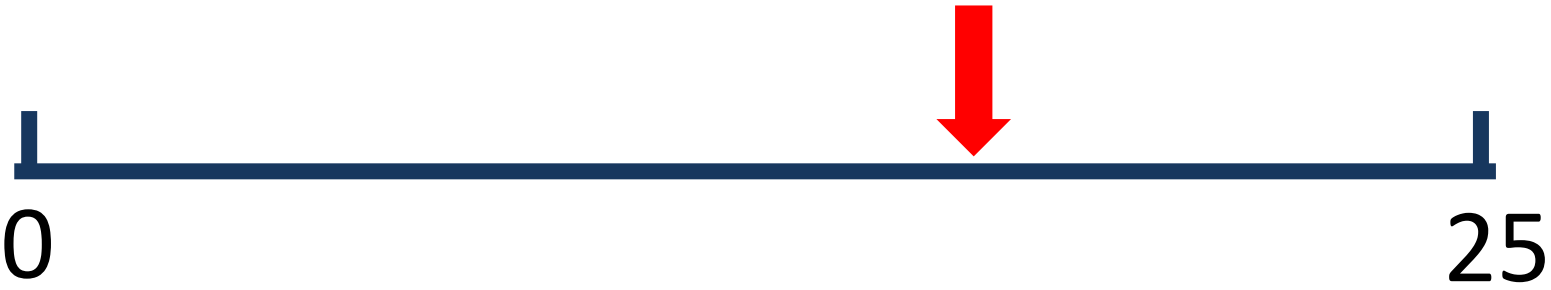

Estimate the following number on a 0 – 25 number line.

15

Click for answer

twinkl

Contents

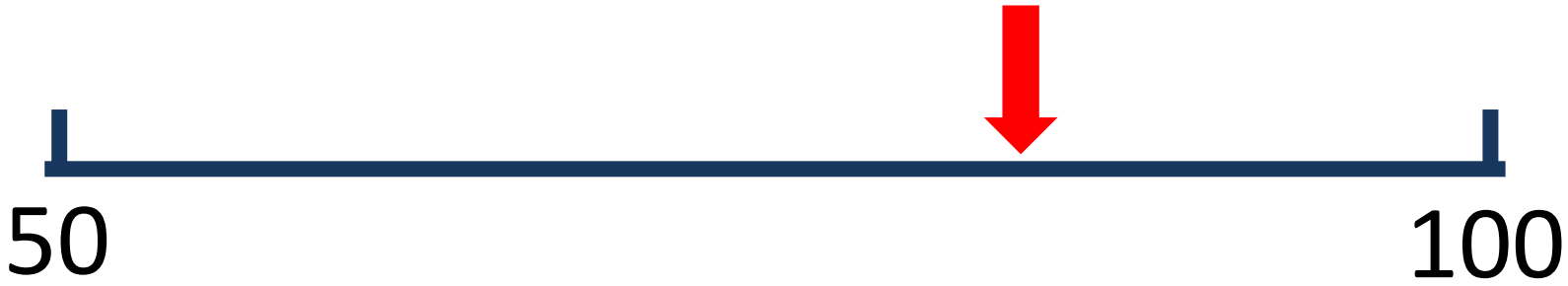

Estimate the following number on a 50 – 100 number line.

80

twinkl

Contents

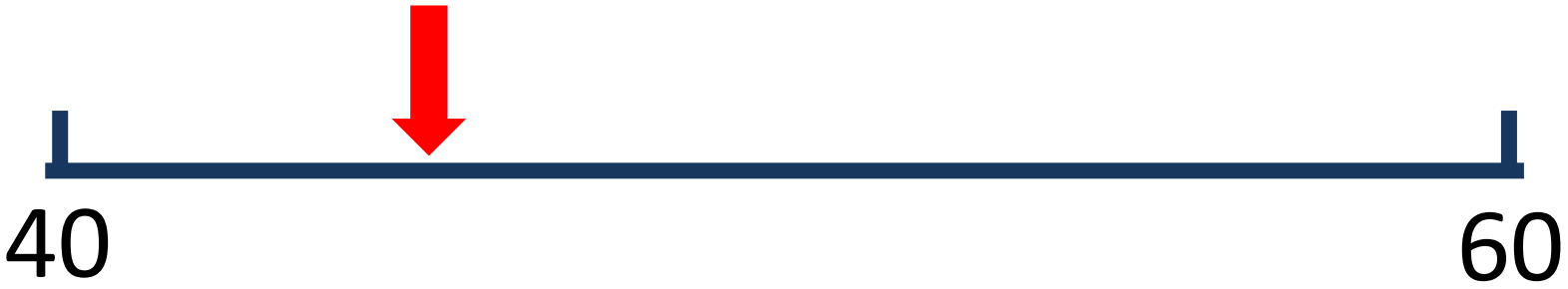

Estimate the following number on a 40 – 60 number line.

45

twinkl

Contents

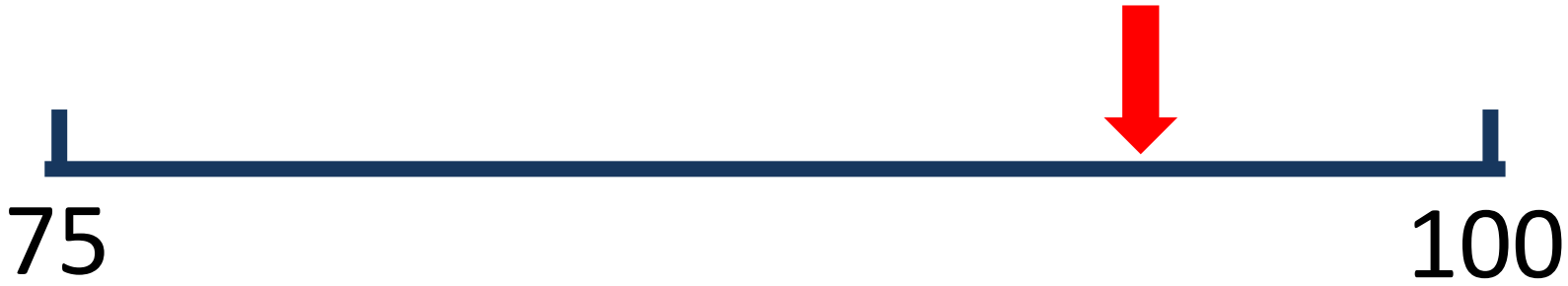

Estimate the following number on a 75 – 100 number line.

90

twinkl

Contents

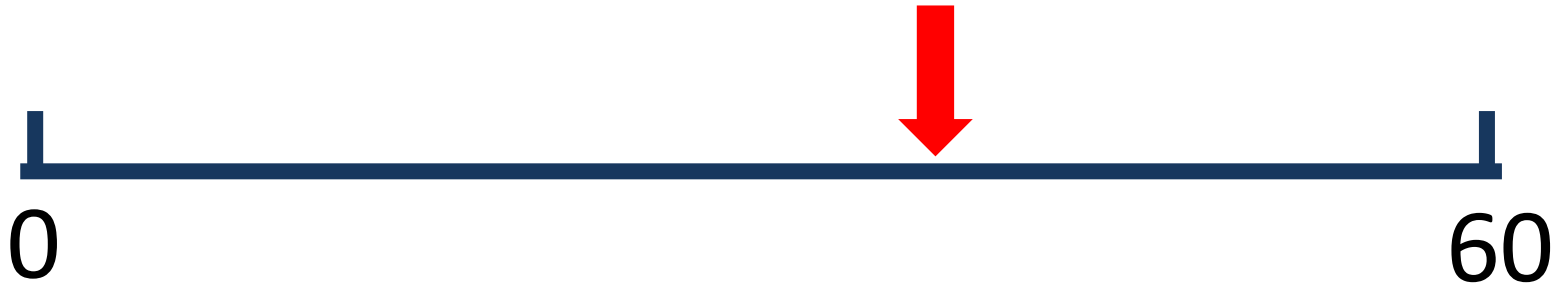

Estimate the following number on a 0 – 60 number line.

40

twinkl

THE END

www.twinkl.co.uk
Copyright © 2010 twinkl Ltd