Friday 5th March 2021

f

ff

l

ll

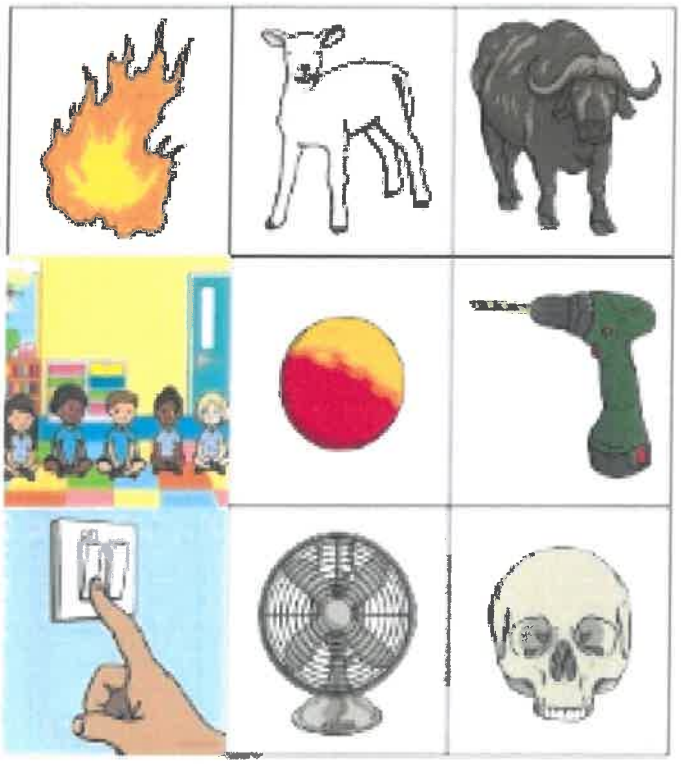

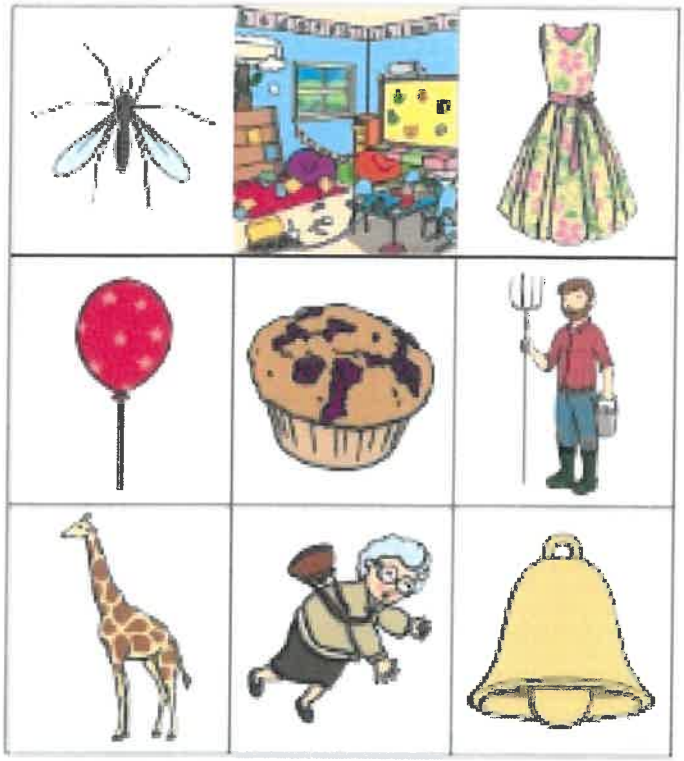

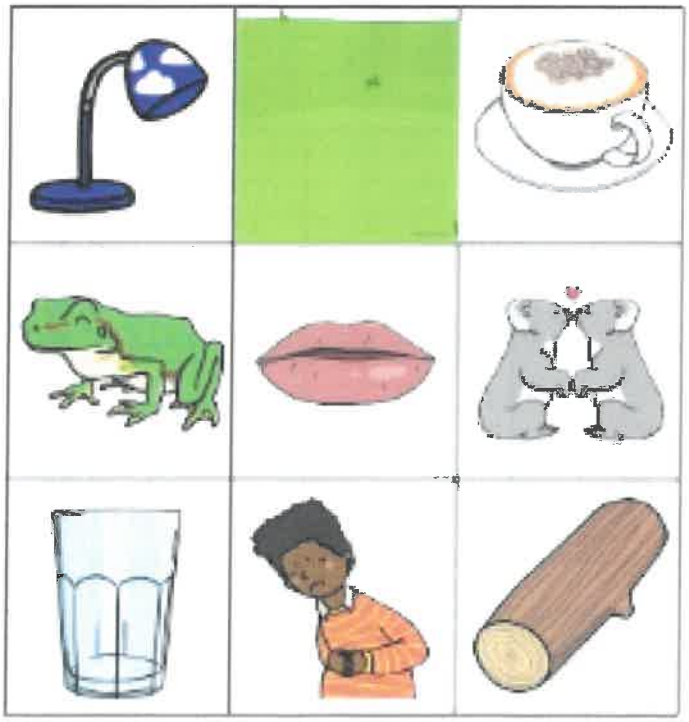

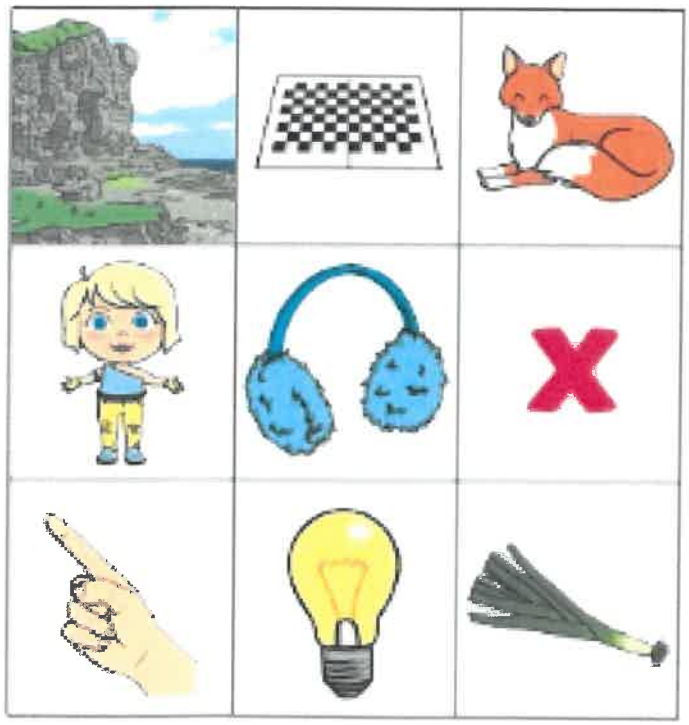

All about the Number...

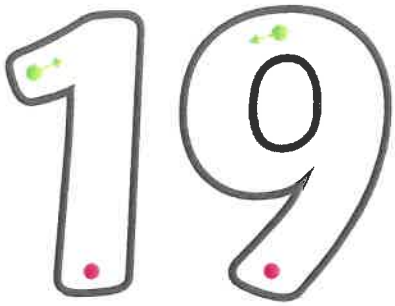

Draw 19 dots on the ten-frames.

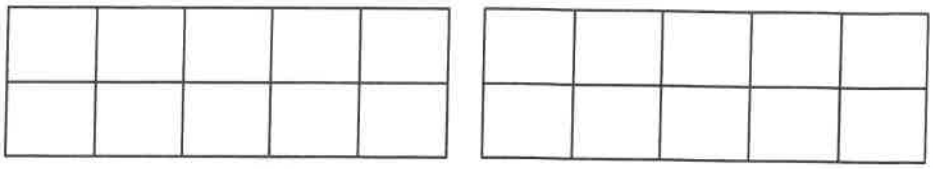

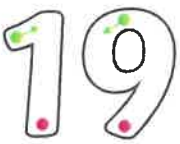

Tom is hammering. He needs 19 nails. Can you draw them?

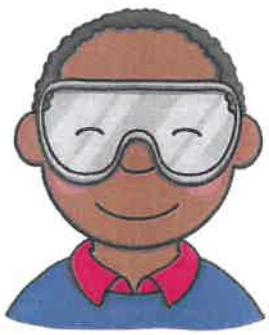

Which sweet jar has 19 sweets? Circle the jar.

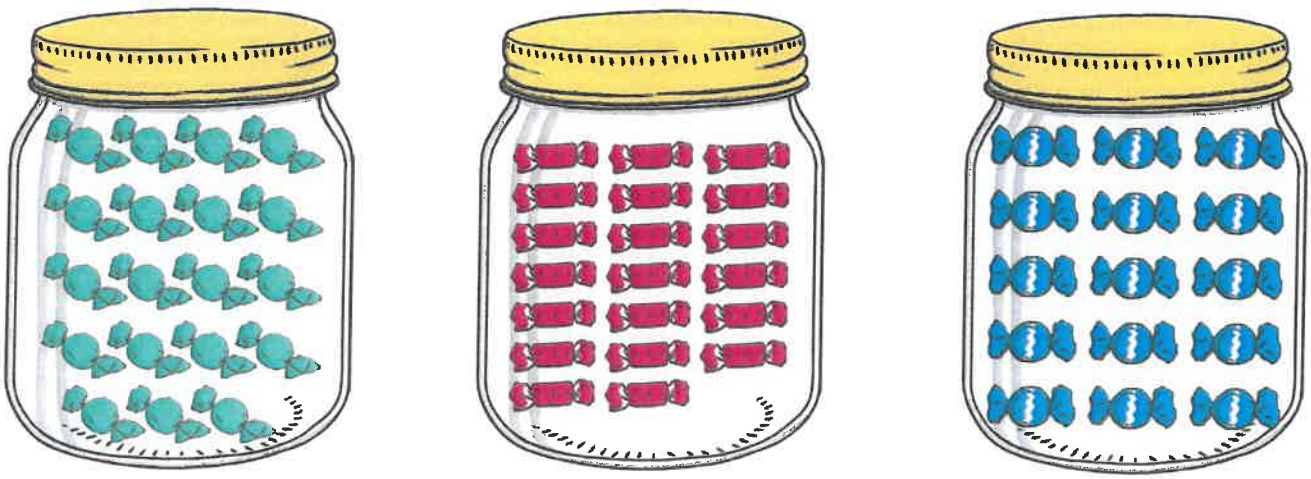

All about the Number...

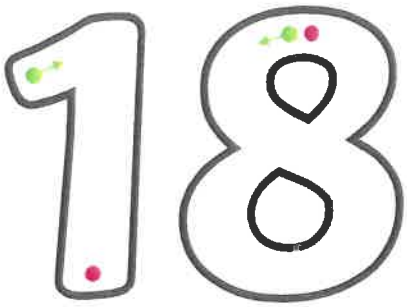

Draw 18 dots on the ten-frames.

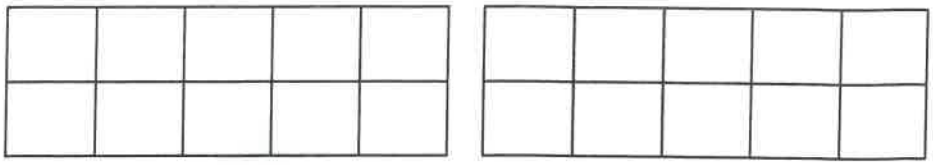

18 18 18 18 18 18

Hattie the hen laid 18 eggs. Can you draw them?

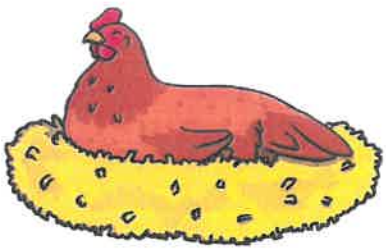

Which sweet jar has 18 sweets? Circle the jar.

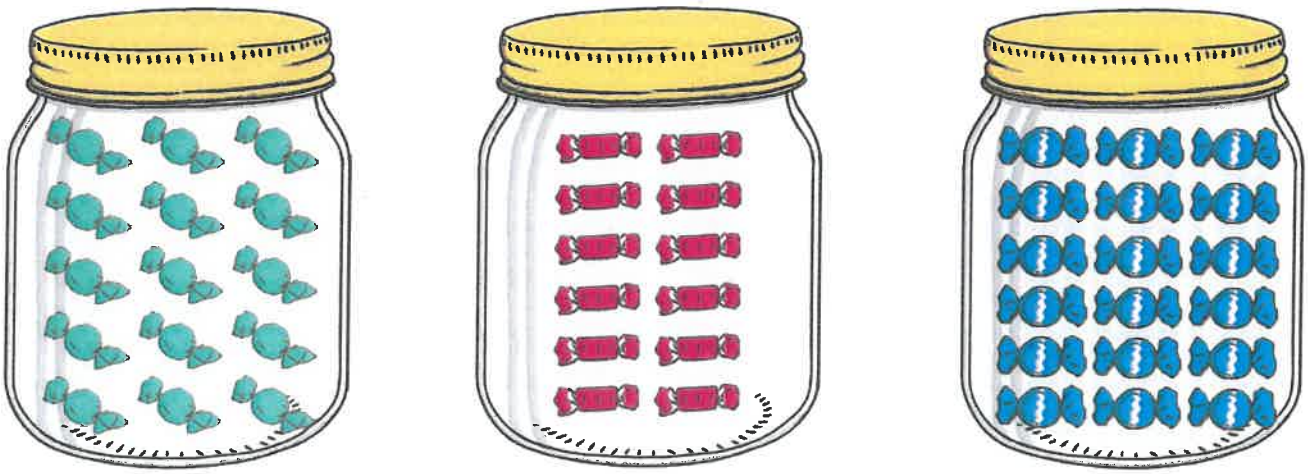